Contents

- MMP poster
- Kate Sheppard
- New Zealand coins
- Parliament buildings
- Suffrage petition
- Auckland Star news article
- 50 dollar banknote
- General or Māori roll
- Citizens' meeting poster
- Students' petition
- Māori electorates
- Voting eligibility
- Vote for me! cartoon

Contents

- Parliament debating chamber
- Three speakers
- Thames local election poster
- MMP pamphlets
- Seats in Parliament
- People in the street
- Tennis NZ Banner
- Your Vote, You Voice
- General Election advertisement
- A speaker and a crowd
- Fake news newspaper
- Fake news site
- Ballot boxes
- Rangatira
- Ants working

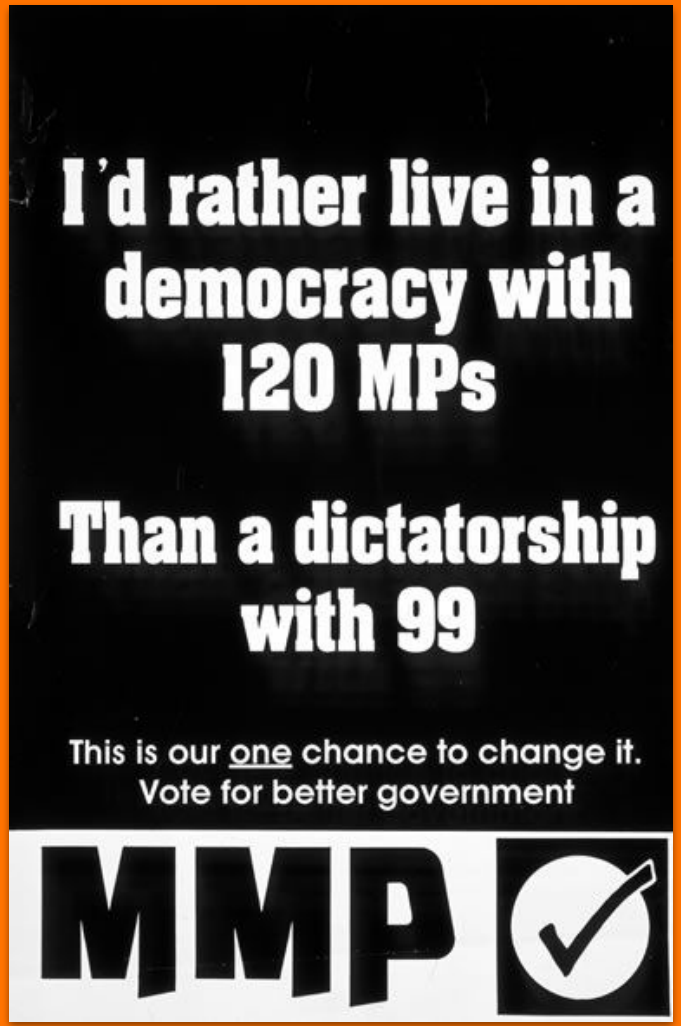
I'd rather live in a democracy with 120 MPs
Than a dictatorship with 99
This is our one chance to change it.
Vote for better government
MMP

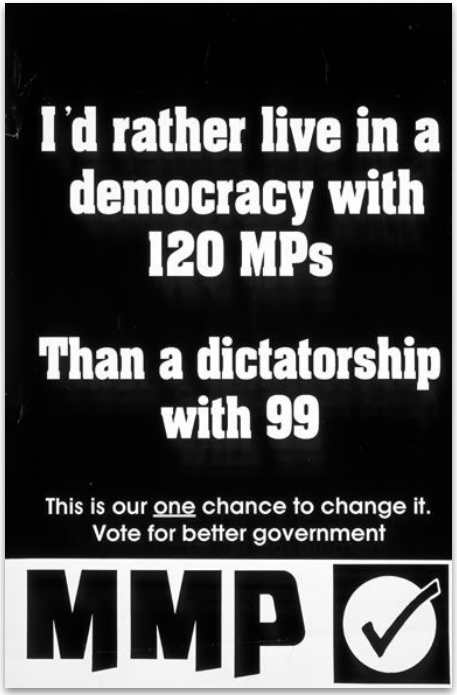

Image: This is a poster from the 1993 referendum campaign. It was designed by supporters of the mixed member proportional system (MMP).

- What is a dictatorship and how is it different from democracy?
- Who is this message from and why?
- What was the result of this referendum?

Source: Alexander Turnbull Library **Reference:** Eph-D-POLITICS-1993

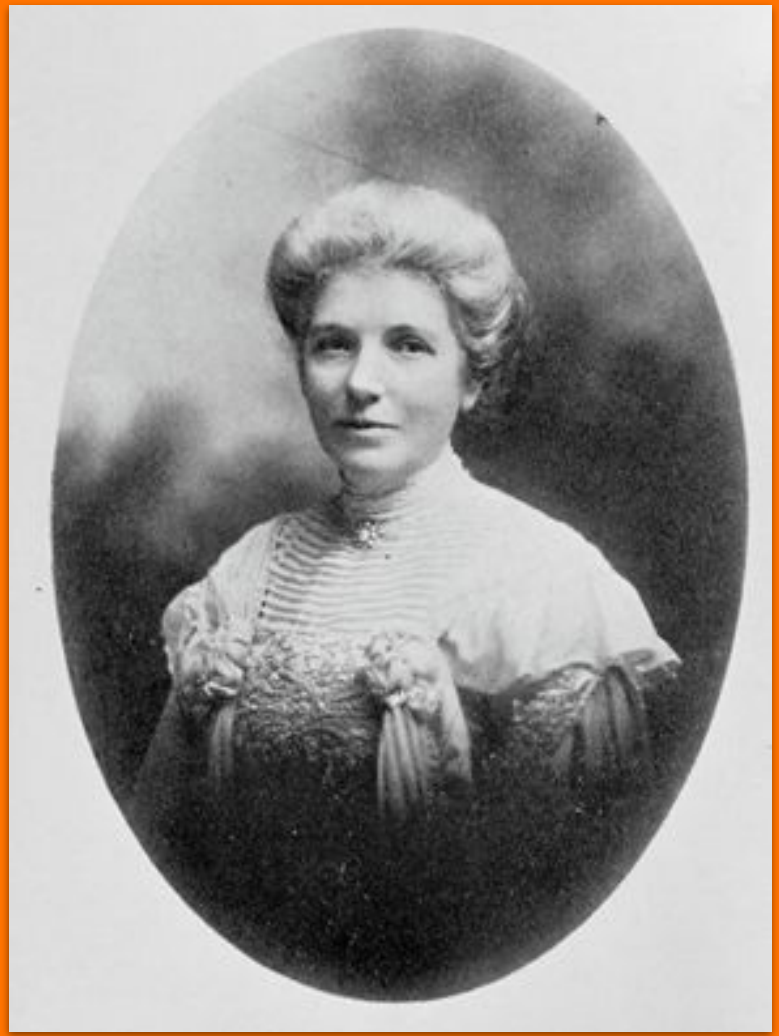

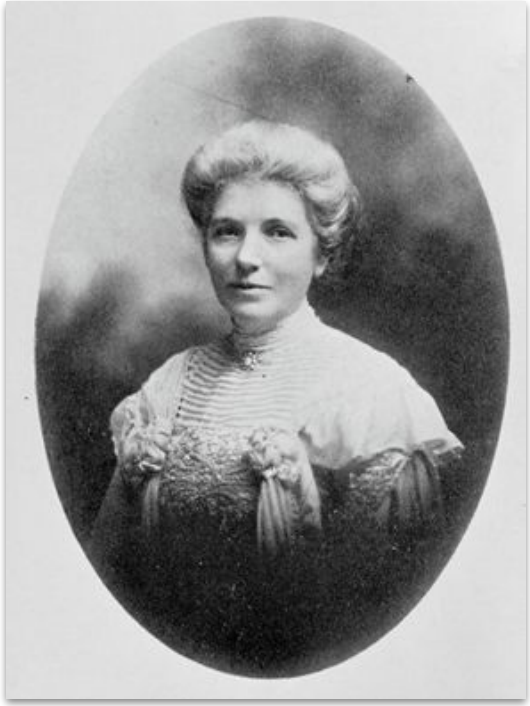

Image: This is a photo of Kate Sheppard taken in 1905.

- Who is Kate Sheppard?
- Why is she considered an important person in the history of New Zealand politics?
- Why is the date 1893 significant in New Zealand?

Source: National Library **Reference:** 1/2-C-09028-F

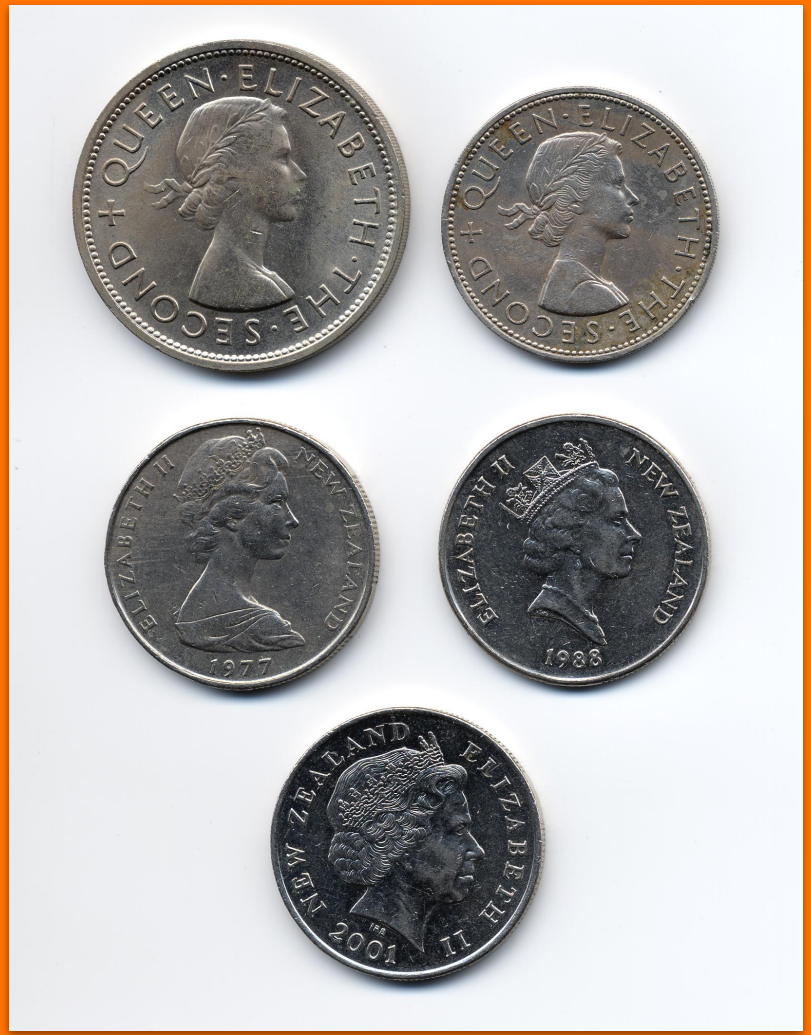
QUEEN·ELIZABETH·THE·SECOND
QUEEN·ELIZABETH·THE·SECOND
ELIZABETH II
NEW ZEALAND
1977
ELIZABETH II
NEW ZEALAND
1988
NEW ZEALAND
ELIZABETH II
2001

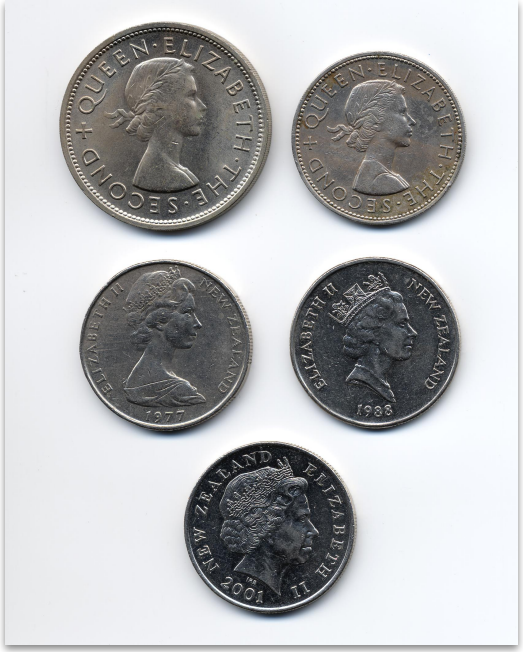

Image: This is a photo of New Zealand coins over time. They show New Zealand's Head of State.

- Who is New Zealand's Head of State?
- What role do they play in New Zealand's law making?
- Do you think we should we should become a republic or remain a monarchy?

Source: Te Ara – The Encyclopedia of New Zealand

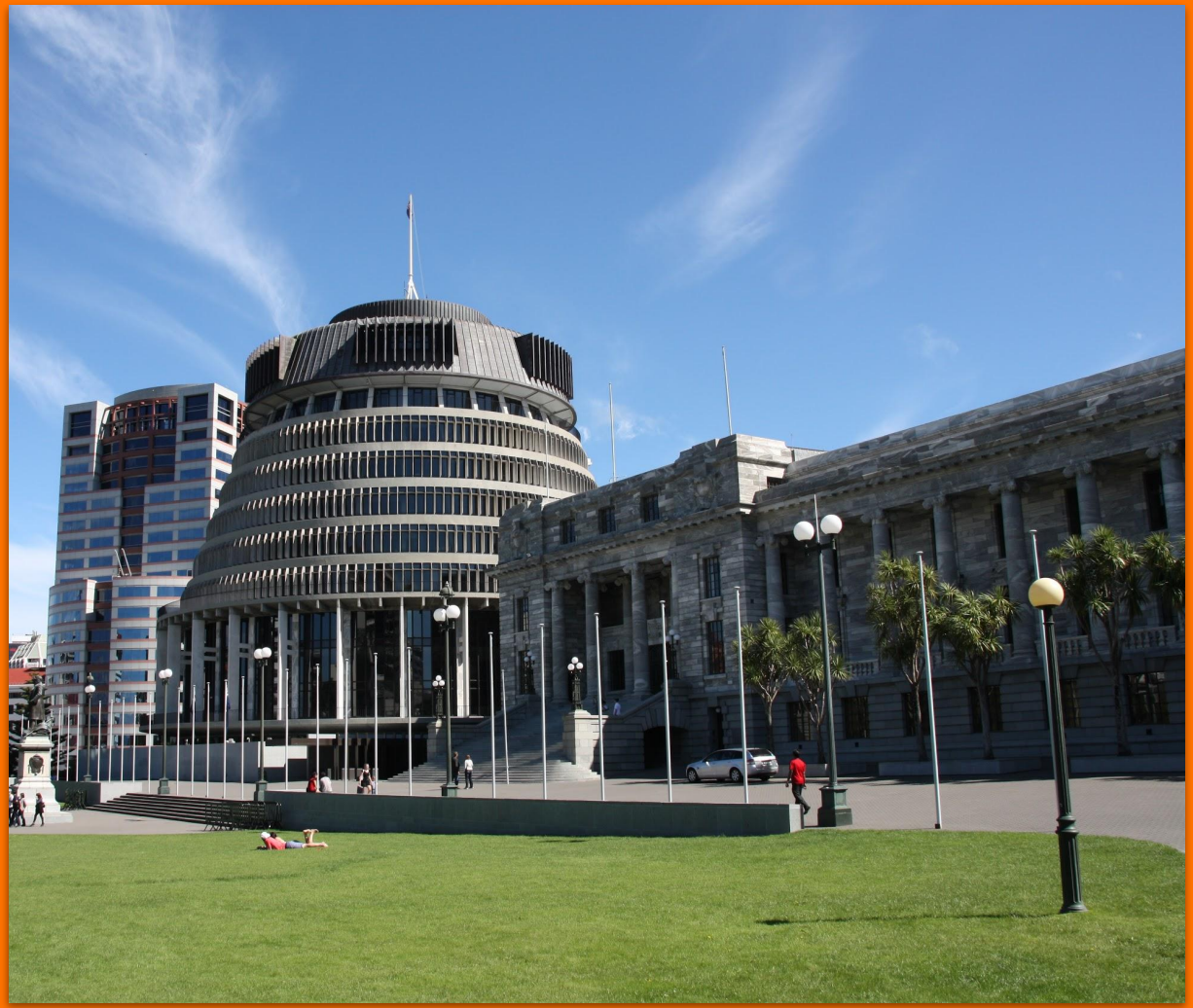

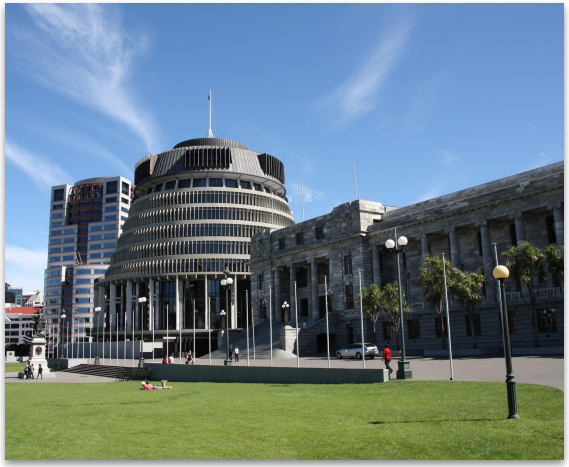

Image: This photo shows three out of the four buildings of New Zealand's Parliament.

- What are the names of these three buildings?
- What are each of them used for?
- There is a fourth building not shown in this photo. What is it and what is it used for?

Source: CanStockPhoto

[To be presented to Parliament at the first Session of 1893.]

To the Honourable the Speaker and Members of the House of Representatives in Parliament assembled.

THE Petition of the undersigned Women, of the age of twenty-one years and upwards, resident in the Colony of New Zealand, humbly sheweth :—

THAT large numbers of Women in the Colony have for several years petitioned Parliament to extend the franchise to them.

THAT the justice of the claim, and the expediency of granting it, was, during the last Session of Parliament, affirmed by both Houses; but, that for reasons not affecting the principle of Women's Franchise, its exercise has not yet been provided for.

THAT if such provision is not made before the next General Election, your petitioners will, for several years, be denied the enjoyment of what has been admitted by Parliament to be a just right, and will suffer a grievous wrong.

THEY therefore earnestly pray your Honourable House to adopt such measures as will enable Women to record their votes for Members of the House of Representatives at the ensuing General Election.

THEY further pray that your Honourable House will pass no Electoral Bill which shall fail to secure to Women this privilege.

And your petitioners, as in duty bound, will ever pray, &c.

NAME.	ADDRESS.
Mary J. Carpenter	Galdhurst
Anna Gilberthorpe	Galdhurst
Susann Clarkson	Hornby
Julia F. Shelton	Hornby.
Jane F Smithie	Johnston
Isabella Chaplin	Templeton
Mary Hansen	Templeton
Louisa Rosendale	Templeton

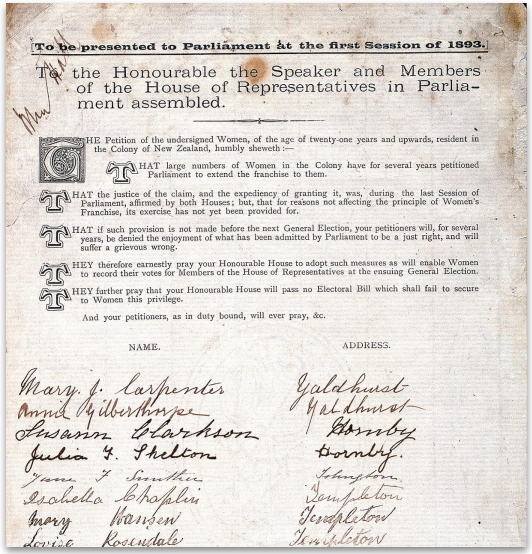

To be presented to Parliament at the first Session of 1893.

To the Honourable the Speaker and Members of the House of Representatives in Parliament assembled.

THE Petition of the undersigned Women, of the age of twenty-one years and upwards, resident in the Colony of New Zealand, humbly sheweth:—

THAT large numbers of Women in the Colony have for several years petitioned Parliament to extend the franchise to them.

THAT the justice of the claim, and the expediency of granting it, was, during the last Session of Parliament, affirmed by both Houses; but, that for reasons not affecting the principle of Women's Franchise, its exercise has not yet been provided for.

THAT if such provision is not made before the next General Election, your petitioners will, for several years, be denied the enjoyment of what has been admitted by Parliament to be a just right, and will suffer a grievous wrong.

THEY therefore earnestly pray your Honourable House to adopt such measures as will enable Women to record their votes for Members of the House of Representatives at the ensuing General Election.

THEY further pray that your Honourable House will pass no Electoral Bill which shall fail to secure to Women this privilege.

And your petitioners, as in duty bound, will ever pray, &c.

NAME.	ADDRESS.
Mary J. Carpenter	Galdhurst
Anna Gilberthorpe	Galdhurst
Susann Clarkson	Hornby
Julia F. Shelton	Hornby.
Jane F. Southin	Templeton
Isabella Chaplin	Templeton
Mary Hansen	Templeton
Lovina Rosendale	Templeton

Image: This is a photo of the Suffrage Petition from 1893. It shows the request that was made by tens of thousands of women to the House of Representatives.

- What is a petition?
- Why do people start a petition?
- What is this petition asking for?

Source: Archives New Zealand – Te Rua Mahara o te Kāwanatanga
Reference: LE 1, 1893/79

There are no electoral rolls for Maori electorates, and the only records available are those of the general election. These show that Western Maori is the largest electorate. Eastern, with 7099 voters, is next, and Northern, with 5630, third. Southern is a very poor fourth. Already the newly-elected member for Southern Maori, Mr. E. T. Tirikatene, has given notice of a question asking for an overhaul of the Act, especially in regard to the system of voting. It is almost universally recognised that there are many difficulties in the conduct of Maori elections, and that several anomalies appear in the Act. One apparent defect is that the Chatham Islands, which for European purposes are part of the Lyttelton electorate, are portion of Western Maori, a North Island seat, for the purposes of the Maori elections. Added emphasis is given to this when it is recognised that Western Maori is the largest Maori electorate, and Southern Maori is the smallest.

There are no electoral rolls for Maori electorates, and the only records available are those of the general election. These show that Western Maori is the largest electorate. Eastern, with 7099 voters, is next, and Northern, with 5630, third. Southern is a very poor fourth. Already the newly-elected member for Southern Maori, Mr. E. T. Tirikatene, has given notice of a question asking for an overhaul of the Act, especially in regard to the system of voting. It is almost universally recognised that there are many difficulties in the conduct of Maori elections, and that several anomalies appear in the Act. One apparent defect is that the Chatham Islands, which for European purposes are part of the Lyttelton electorate, are portion of Western Maori, a North Island seat, for the purposes of the Maori elections. Added emphasis is given to this when it is recognised that Western Maori is the largest Maori electorate, and Southern Maori is the smallest.

Image: This is an excerpt from the Auckland Star newspaper on 29 October 1932.

- What is the main issue discussed in the article?
- What is a Māori electorate?
- How are the boundaries of an electorate decided?

Source: Papers Past **Reference:** Auckland Star, Volume LXIII, issue 257, 29 October 1932

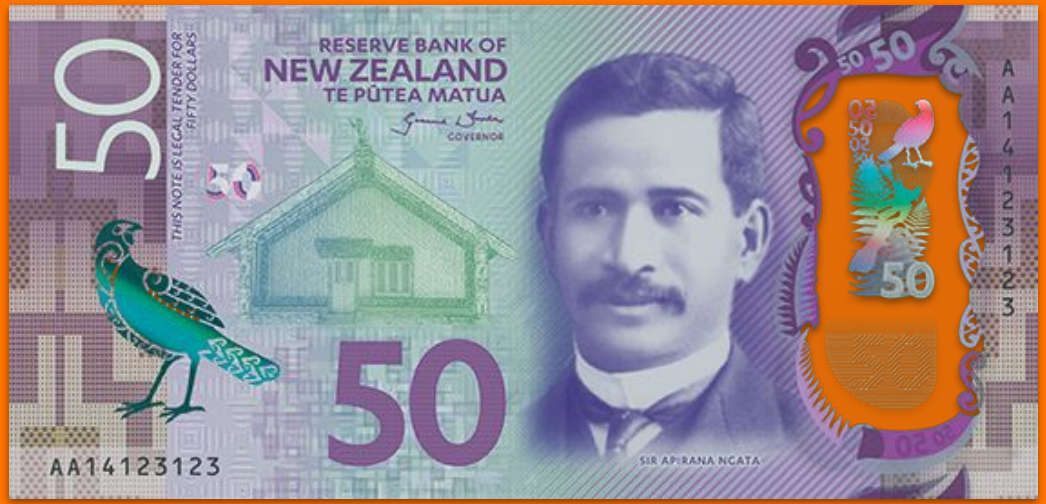
50
THIS NOTE IS LEGAL TENDER FOR FIFTY DOLLARS
RESERVE BANK OF
NEW ZEALAND
TE PŪTEA MATUA
GOVERNOR
50
AA14123123
SIR APIRANA NGATA
AA14123123

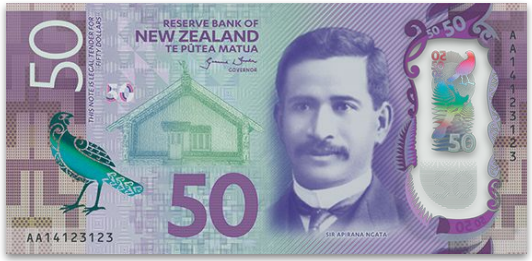

Image: This is a photo of one side of a New Zealand $50 note. There are images on the note that have significance to New Zealand.

- Who is the man on this New Zealand $50 note and why is he honoured in this way?
- What does rangatira mean? What makes a good rangatira?
- What are the other images on the note, and why are they there?
- What would you put on a bank note to represent New Zealand?

Source: Reserve Bank, Flickr

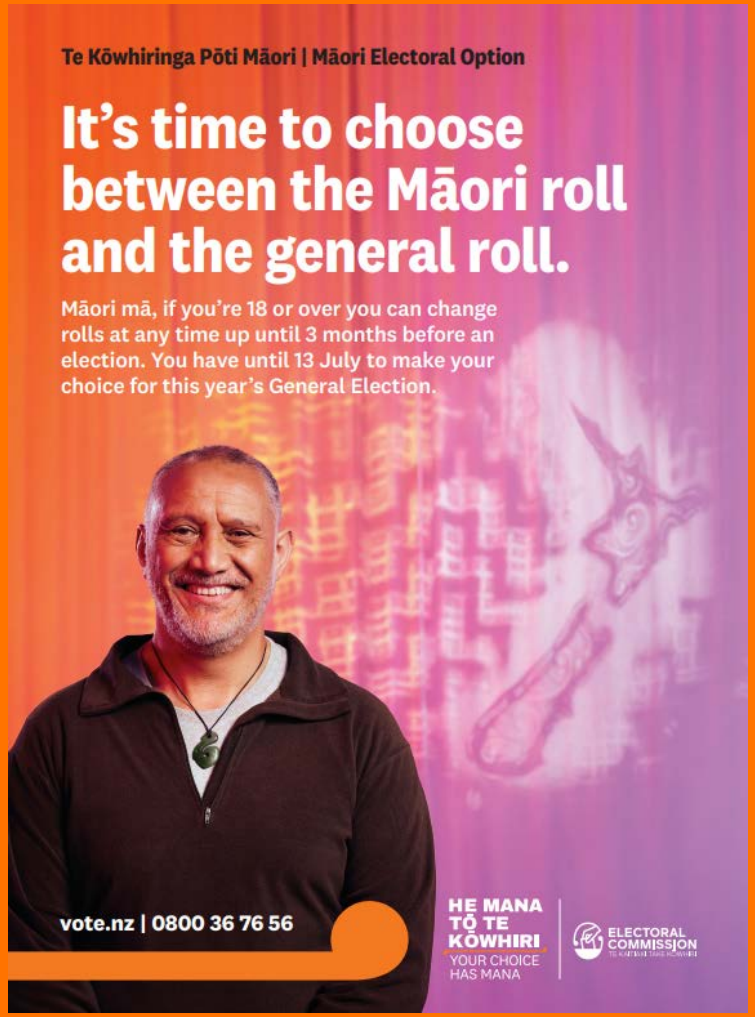
Te Kōwhiringa Pōti Māori | Māori Electoral Option
It's time to choose between the Māori roll and the general roll.
Māori mā, if you're 18 or over you can change rolls at any time up until 3 months before an election. You have until 13 July to make your choice for this year's General Election.
vote.nz | 0800 36 76 56
HE MANA TŌ TE KŌWHIRI
YOUR CHOICE HAS MANA
ELECTORAL COMMISSION

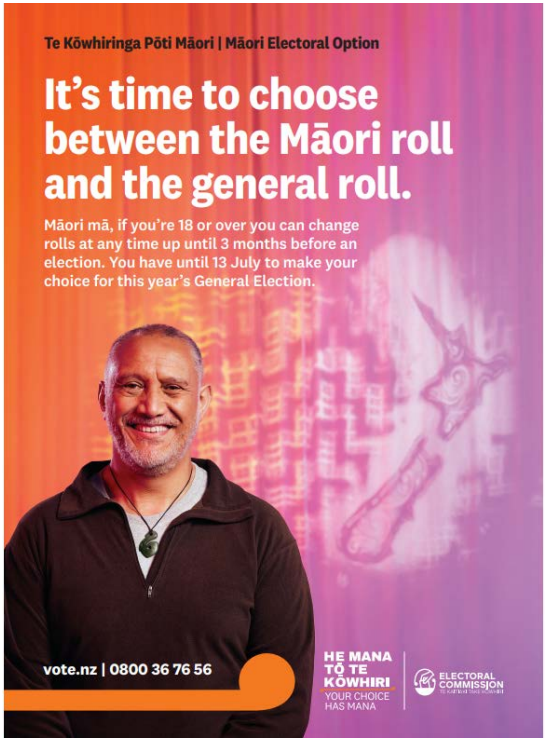

Image: This is promotional material from 2023. It advertises the right of Māori to choose which electoral roll they want to be registered on.

- What is an electoral roll?
- What is its purpose?
- Why might someone choose to be on the Māori roll?

Source: Electoral Commission

Citizens' Meeting

AT

Opera House,

Sunday, 9th

Facts of the Dispute from a Citizen's Viewpoint.

Prominent Wellington Citizens will Speak.

Waterside Workers' Band will Play.

Collection for Strikers' Wives and Children.

"Worker" Print 5000/11/13—514.

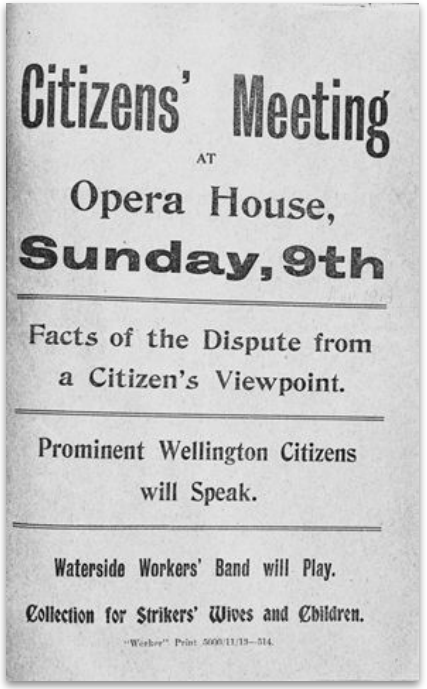

Image: This is a poster advertising an upcoming public meeting to discuss a general strike by wharf workers. They wanted the Government to "withdraw all armed troops at once."

- Why do people come together to discuss an issue?
- What actions might be decided on in a meeting to get their voices heard by, and acted on, by government?
- Can you think of other examples in New Zealand's history where people came together to discuss an issue that they wanted the Government to address?

Source: Alexander Turnbull Library **Reference:** PUBL-0062-02

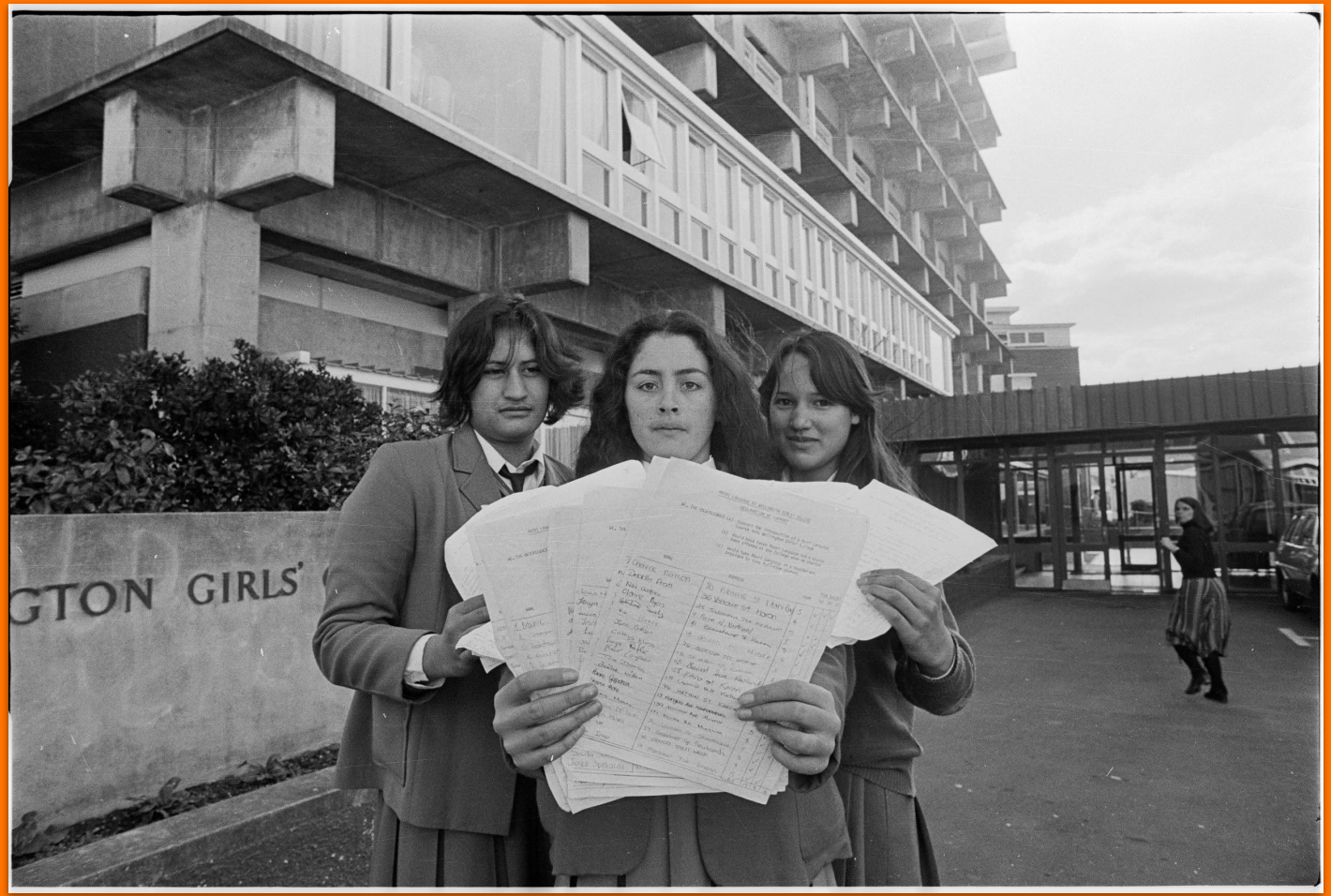
GTON GIRLS'

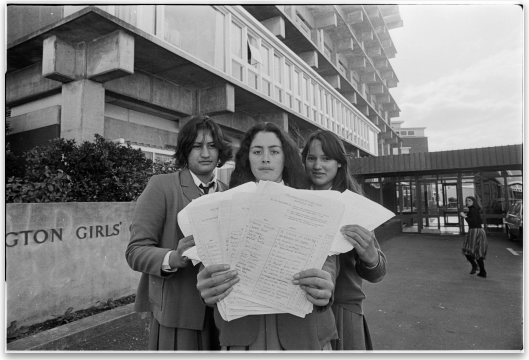

Image: This is a photo from 1980. It shows Māori pupils of Wellington Girls' College with a petition they created themselves.

- What is a petition?
- What does this petition ask for?
- How many people signed this petition?
- What kind of petition would you start at your school?

Source: National Library **Reference:** EP/1980/2467/24A-F

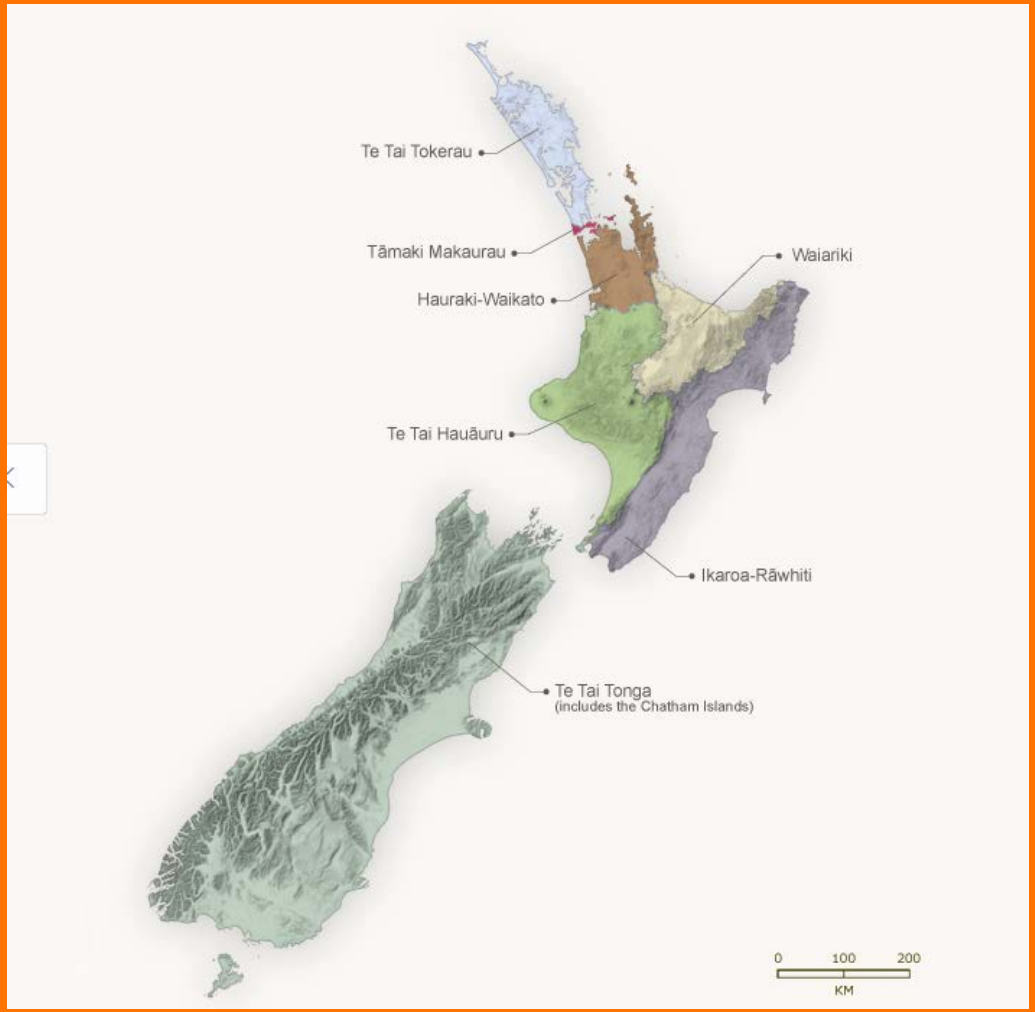
Te Tai Tokerau
Tāmaki Makaurau
Hauraki-Waikato
Waiariki
Te Tai Hauāuru
Ikaroa-Rāwhiti
Te Tai Tonga
(includes the Chatham Islands)
0
100
200
KM

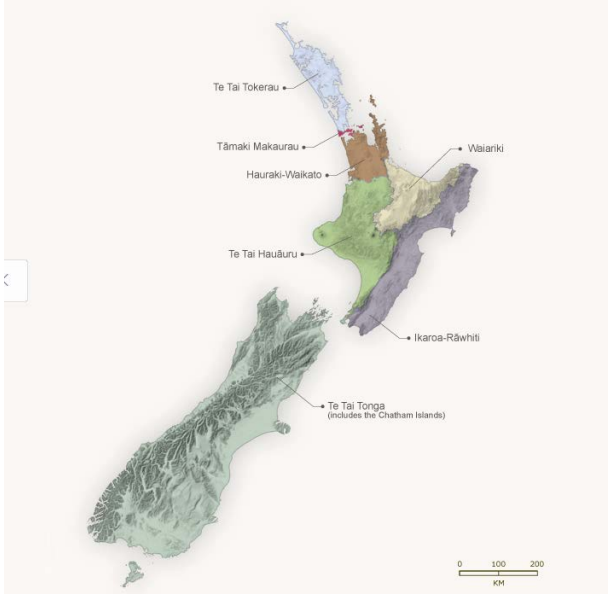

Image: This is a map of New Zealand showing the names and boundaries of the Māori electorates in 2023.

- What is an electorate?
- Why are some electorates larger than others?
- Do electorates ever change?
- Which electorate do you belong to?

Source: Māori electorates map – Ngā māngai – Māori representation – Te Ara Encyclopedia of New Zealand

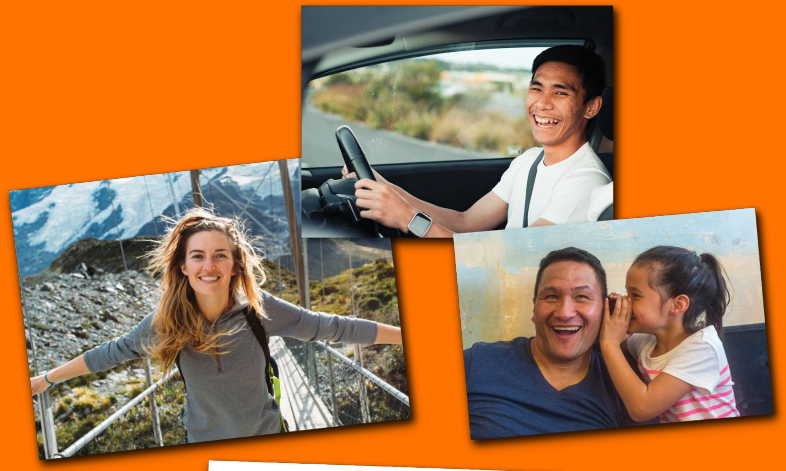

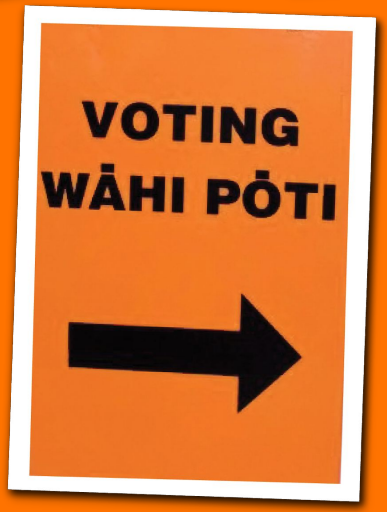
VOTING
WĀHI PŌTI

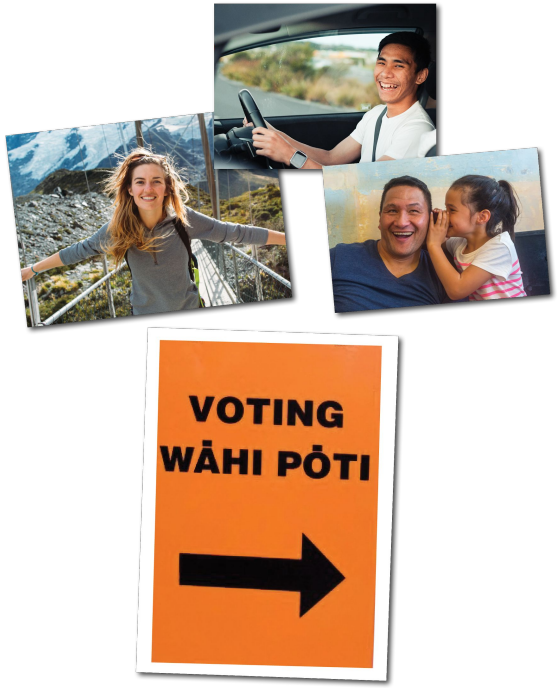

Image: A general election voting sign with photos of four people, all in New Zealand.

- Which people in these photos do you think can vote?
- How did you decide who you think can vote?
- What determines whether a person can vote in New Zealand?

Source: iStock and the Electoral Commission

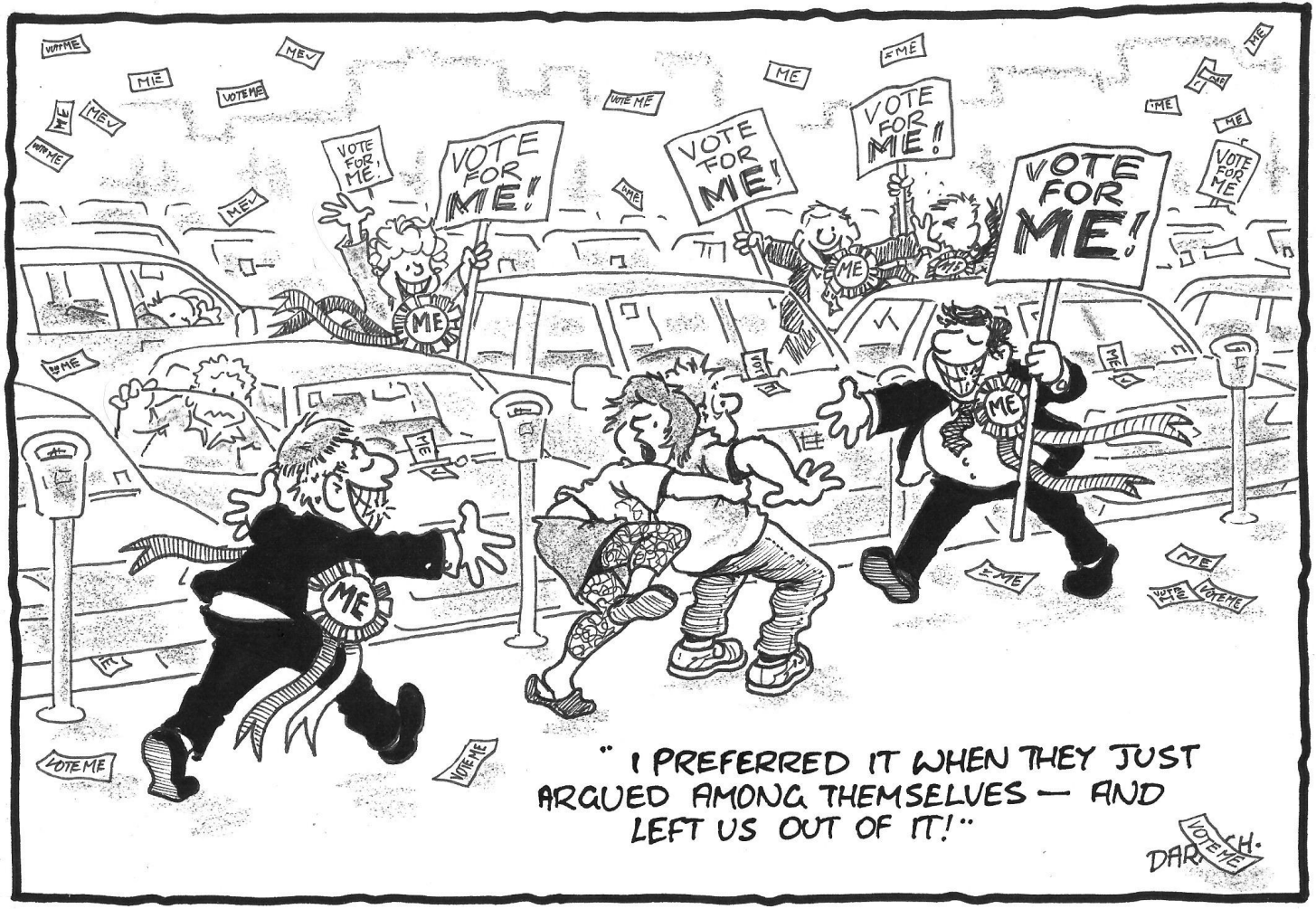
VOTE FOR ME!
VOTE FOR ME!
VOTE FOR ME!
VOTE FOR ME!
VOTE FOR ME!
ME
VOTE ME
" I PREFERRED IT WHEN THEY JUST ARGUED AMONG THEMSELVES — AND LEFT US OUT OF IT!"
DARCH.

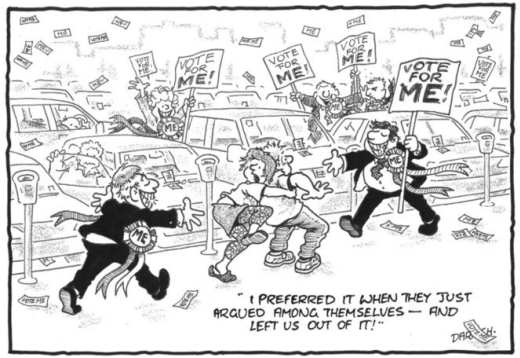

Image: This is a political cartoon showing two people being approached by people with signs saying “Vote for me!”

- What is the message of this image?
- Who are the people with the signs?
- What are the people in the middle doing? Why?

Source: Alexander Turnbull Library **Reference:** Eph-D-POLITICS-1993

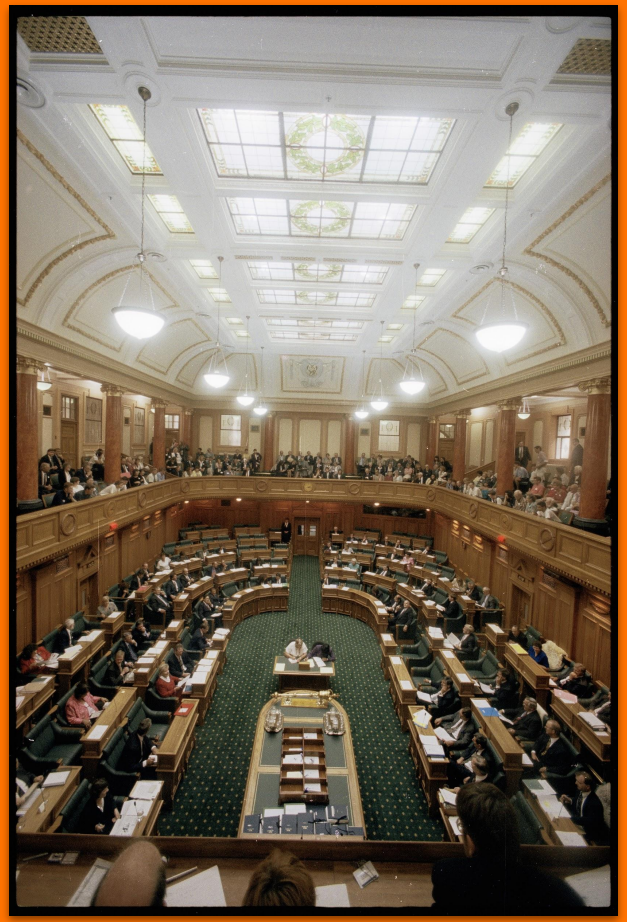

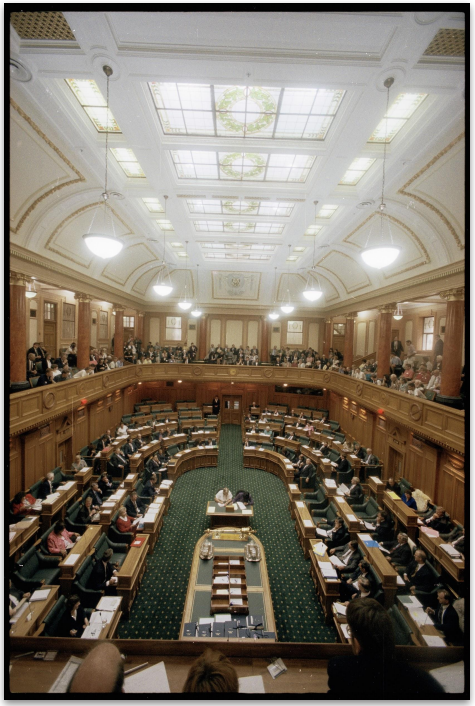

Image: This is a photo showing the inside of the debating chamber of New Zealand's House of Representatives in Parliament Buildings, Wellington.

- Who sits in the very front of the chamber (in the place where this photo is taken)?
- Who sits in the seats closest to the front of the chamber? Why?
- Who are the people up in the gallery? Why are they there?

Source: National Library **Reference:** EP/1996/0555/36A-F

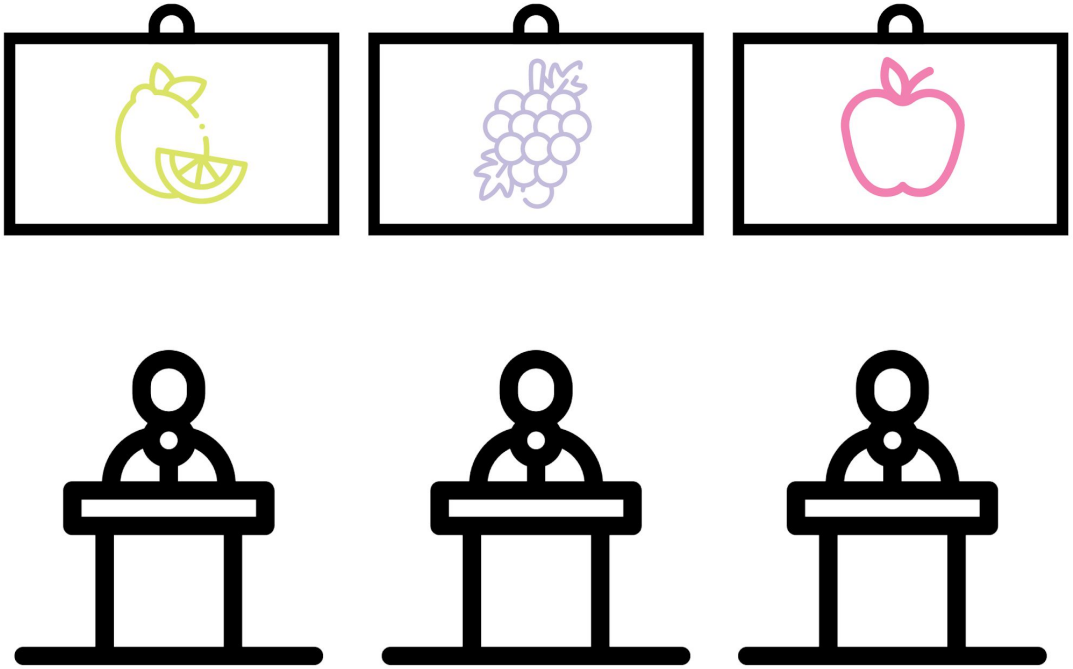

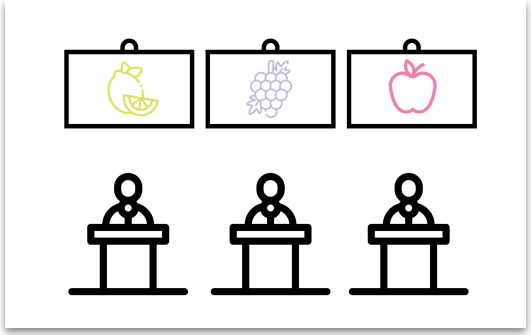

Image: This image shows three people standing at lecterns on a stage facing an audience. Each of the three people on the stage have their own sign hanging above them.

- What do you think the different signs represent?
- Why are there multiple signs instead of one flag for all three people?
- Which system of government do you think this image represents?

Source: Freepik and Darius Dan

LOCAL ELECTIONS 2019

INFRASTRUCTURE
SPORTS FACILITIES
ROADS
DRINKING WATER
PARKS
AFFORDABLE RATES
RUBBISH AND RECYCLING
QUALITY SERVICES
CLEAN ENVIRONMENT
ECONOMIC DEVELOPMENT

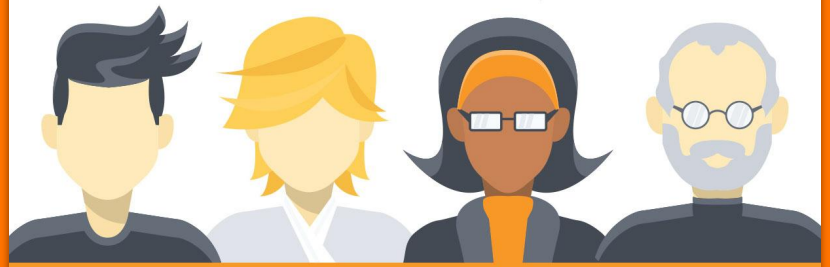

What's important to your community?

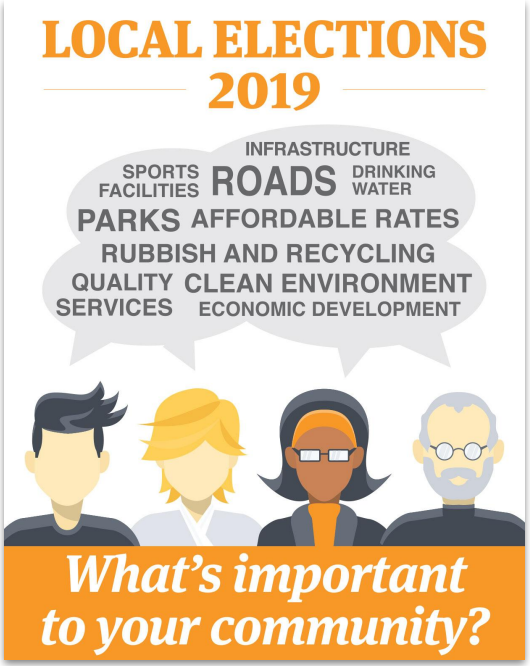

Image: This is a District Council poster advertising the 2019 Local Elections. It highlights some of the things that are decided and actioned by local government.

- What are local elections?
- What are the three different forms of government in New Zealand? What are they responsible for?
- Have there been any decisions made by your local government that you feel were great decisions? If so, why?

Source: Thames Coromandel District Council

AM I MAD OR ARE THE PROPOSED ELECTORAL CHANGES PLAIN STUPID???

FPP HAS OBVIOUS ANOMALIES AND UNFAIRNESS

But MMP

has simply not been thought through and is even wor

Has anybody (including Peter Shirtcliffe) thought the following through?

If so, they are certainly not promoting it.

WE THE PUBLIC

ARE JUST BEING TAKEN FOR A

Stupid anomalies people miss — especially the

EXAMPLE

	Seats Won		% of Vote	% of Vote Allocation of Seats	Party Seats	Total
NAT	36		40	48	12	48
LAB	21		32	38	17	38
ALLIANCE	2		15	18	14	16
NZ FIRST	1		13	15	15	16
	60		100	120	60	120

WHAT'S THE POINT OF THIS AD???

Tick the top box

Reject MMP

MMP: Did you know?

The Most Important Electoral Decision You'll Ever Make.

In this year's ref... you will be voting ... the current First ... ral system ... Member

The Electoral Reform Coalition

The ERC is a non-profit society. It was formed in ... to campaign for a better

...etone

...-378-8500

The Royal Commission on the Electoral System

In 1984 the government set up a Royal Commission to study our voting system. It was chaired by the **Honourable Mr Justice Wallace**.

After a $2 million, 2-year study, the Commission **unanimously recommended MMP** as *"the best voting system for New Zealand's present and future needs."* It said that MMP was fairer, it could give us better government, and should give all New Zealanders fair representation in parliament.

Why MMP has 120 MPs

The Royal Commission argued for more MPs whatever the voting system. More MPs means fewer mistakes in law making, less power for Cabinet, and better representation for the people. Parliament agreed. But only for MMP.

Why you should vote for MMP

AYE!

THOSE MAGNIFICENT GOOD...

NO!!

Vote for a better Future

MMP

Mixed-Member Propor...

fair voting s... every vote c...

stable go... extra MP... to be ac... to the ...

pro... m... s...

...ve no effect ...there for life ...n get no seats ...l the party with ...e election

...cratic ...ment ...r changes forced on New ...ers by a few powerful ...ans in cabinet

...oken promises ...r example, increased ...unemployment....health and ...education charges without voter ...ent

...is not the issue- ...c system

It is 100 years since women gained the vote.

It is 60 years since the first woman was elected to Parliament

We have only 15 women MPs, and 82 men MPs.

Women are still on the fringe of government.

Women make up over 50% of the population. In a democracy, all the people should be fairly represented.

Make Your Vote Count: Vote MMP

This leaflet has been produced jointly by:

Women's Electoral Lobby
PO Box 11-285, Wellington
Phone: 04-562-8992, Fax 04-475-3552

and

The Electoral Reform Coalition
PO Box 38-758, Petone
Wellington: Ph 04-471-1009, Fax 471-1011
Auckland: Ph 378-8500

Donations welcome

"The crudity and unfairness of the present method of election ... and our clumsy system of voting still goes on sending men to Parliament for whom only a minority of their constituents have voted, leaving the majority quite unrepresented. As a representative system it is a sham, a delusion, and a snare to the unthinking"

- Kate Sheppard,
Address to the National Council of Women, 1902

Proportional representation was proposed by the suffragists in 1893. In 1993 we can now vote for MMP.

Women an... MM...

MM...

Make Your...

WOMEN'S ELE...
ELECTORAL RE...

Did you know...

Voting for change will have far reaching consequences for our country. This vote represents the most important constitutional decision most of us will ever make.

MMP would increase the number of MPs to a minimum of 120. These additional MPs would cost at least an extra $4.7 million per year*. This figure does not even include hidden costs such as extra superannuation schemes and other luxuries.

*Source: Parliamentary Service (August 1993)

More MPs, More Costs.

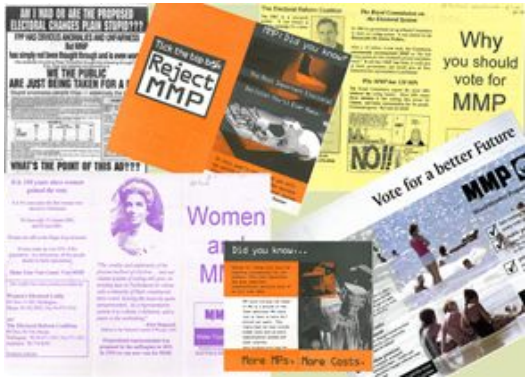

Image: This image shows a collection of campaign materials for and against MMP.

- What is MMP?
- Under MMP, what are the two ways a political party gets to form the new government?
- What is FPP? And why did New Zealand change to MMP?

Source: Parliamentary Service

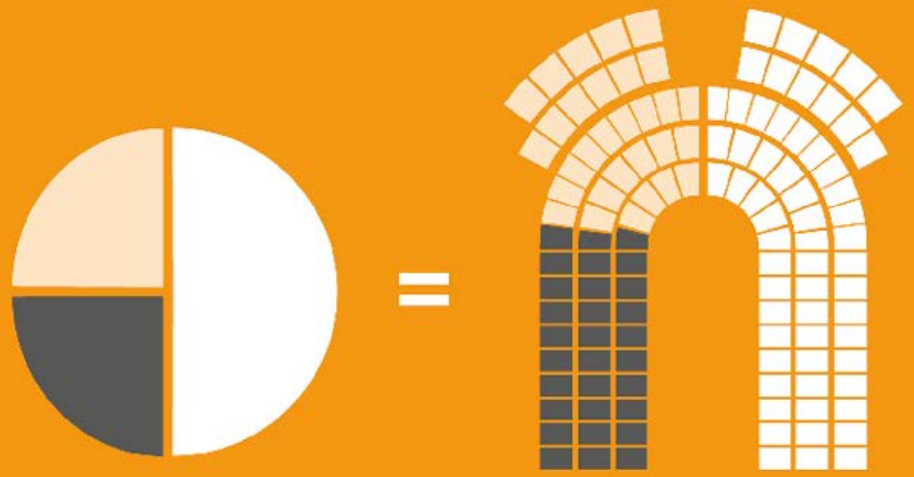

This proportion of the party votes

=

The same proportion of seats in Parliament

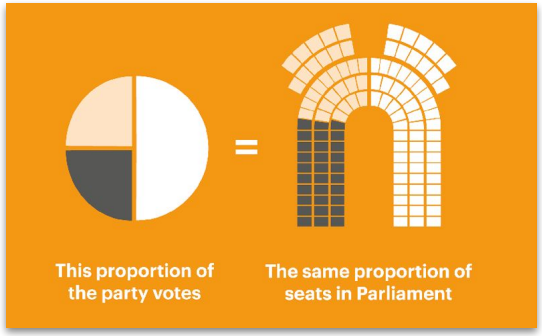

Image: This illustration shows that parties with the biggest share of the party vote will get more seats in Parliament.

- What does this image illustrate in regard to New Zealand general elections?
- What is a “party vote”? What other type of vote do we get in New Zealand general elections?
- Why would you want your party to get the most seats in Parliament?

Source: Electoral Commission

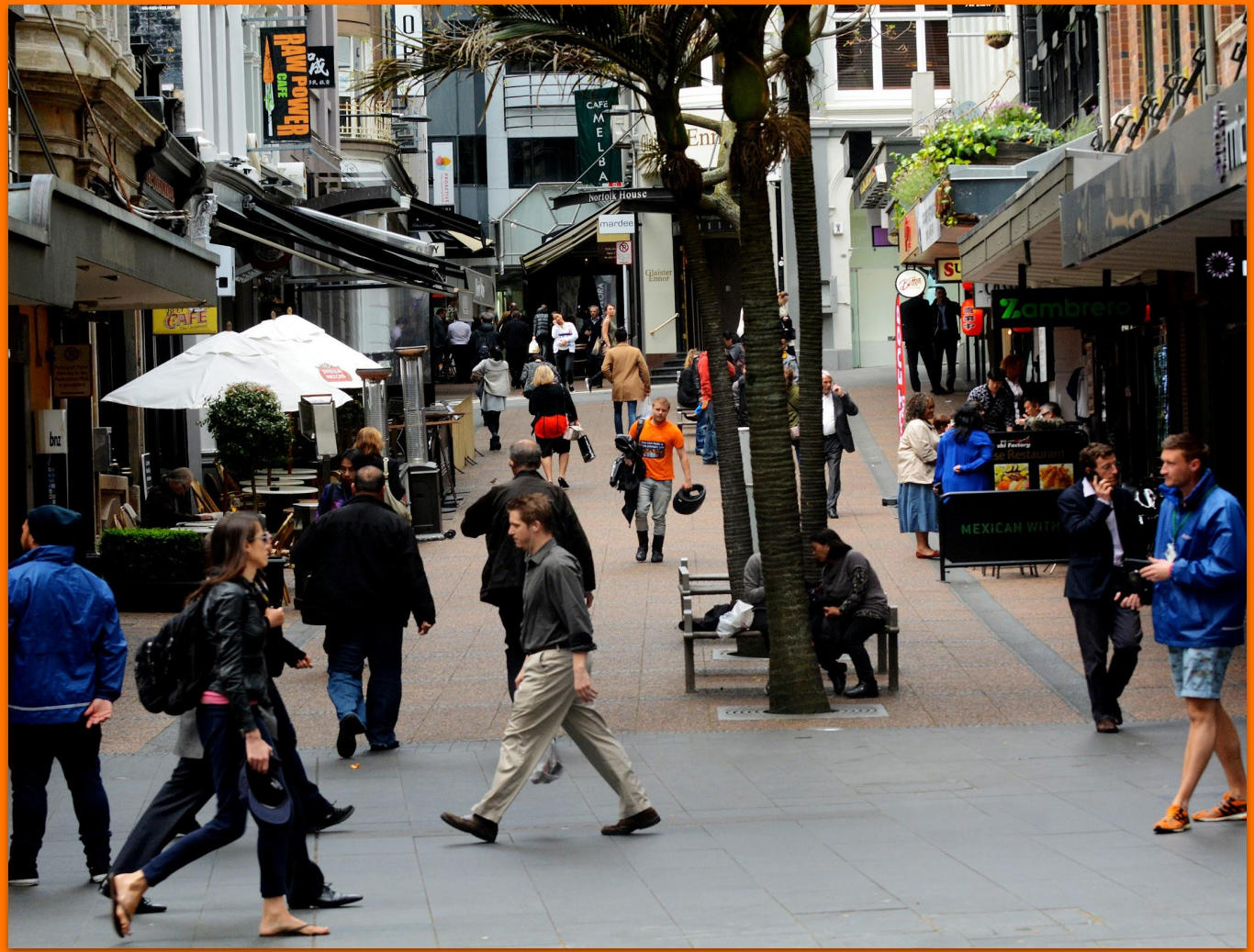
RAW POWER
CAFE
CAFE
MELBA
Norfolk House
marden
Zambrero
MEXICAN WITH

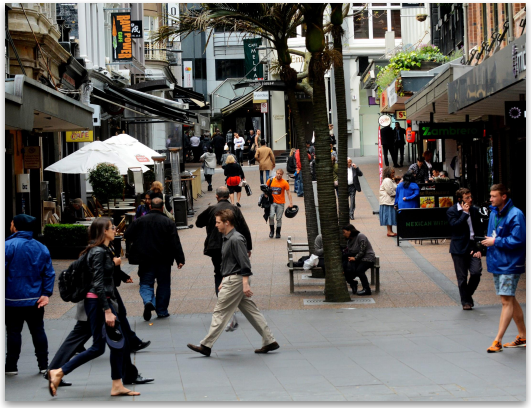

Image: This is a photo of a crowd of people in a city.

- How do the people in this picture look different from each other? How do they look the same?
- Many will have different beliefs and values to other groups of people. Why do people have different beliefs and values?
- How does New Zealand try to give people with different beliefs and values a say in how the country is run?

Source: iStock

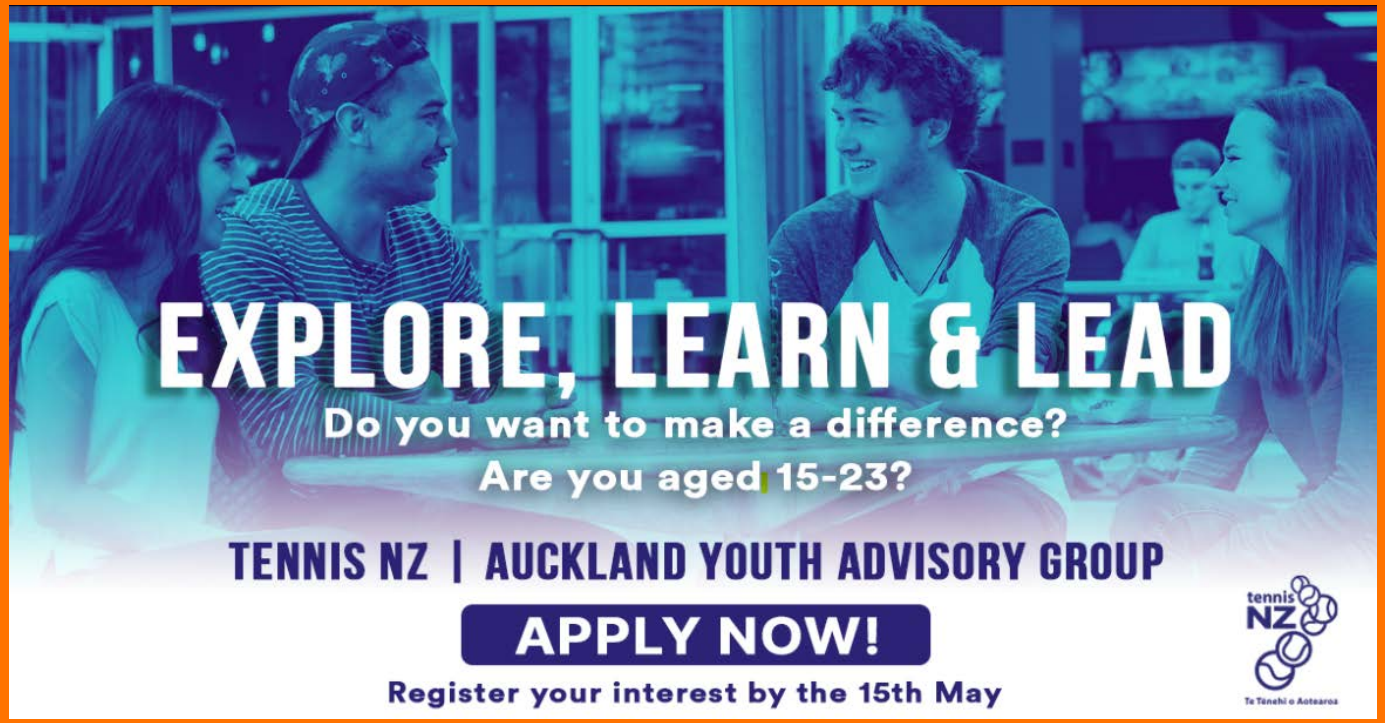
EXPLORE, LEARN & LEAD
Do you want to make a difference?
Are you aged 15-23?
TENNIS NZ | AUCKLAND YOUTH ADVISORY GROUP
APPLY NOW!
Register your interest by the 15th May
tennis NZ
Te Tēnehi o Aotearoa

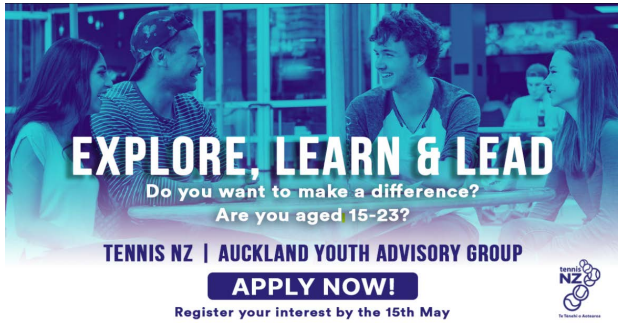

Image: This is a Tennis NZ banner from 2022 advertising for youth to join a Youth Advisory Group.

- Who is this poster aimed at?
- Why would Tennis NZ want youth to have a say?
- How do you think they choose people for the Youth Advisory Group?

Source: Tennis NZ

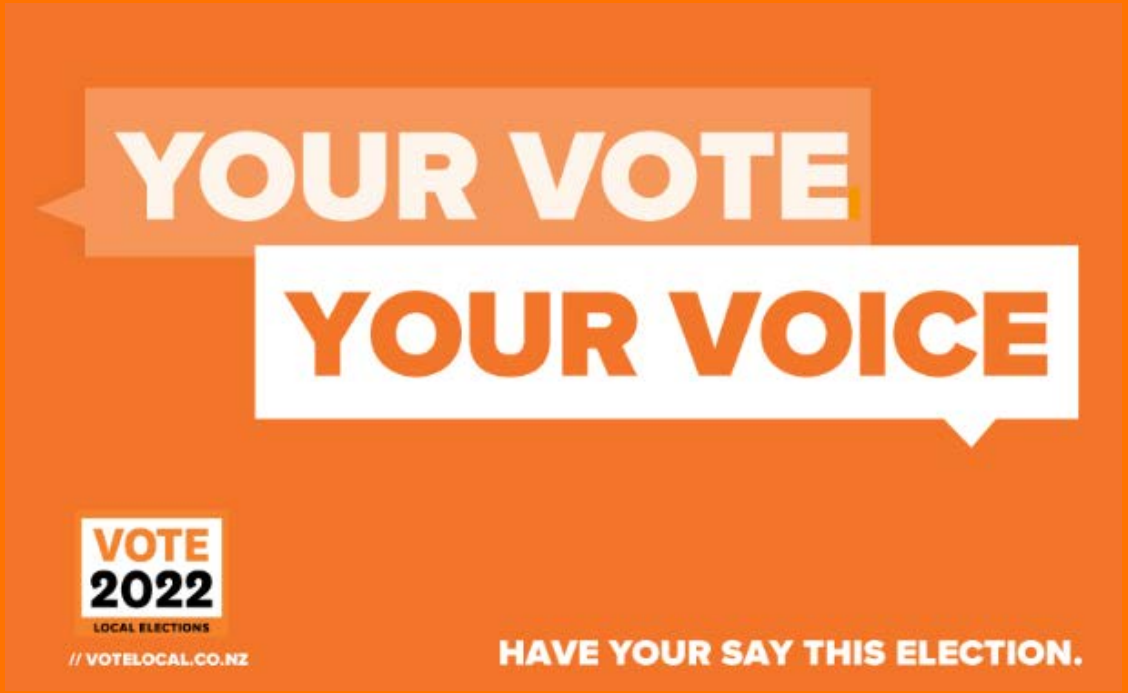
YOUR VOTE
YOUR VOICE
VOTE
2022
LOCAL ELECTIONS
// VOTELOCAL.CO.NZ
HAVE YOUR SAY THIS ELECTION.

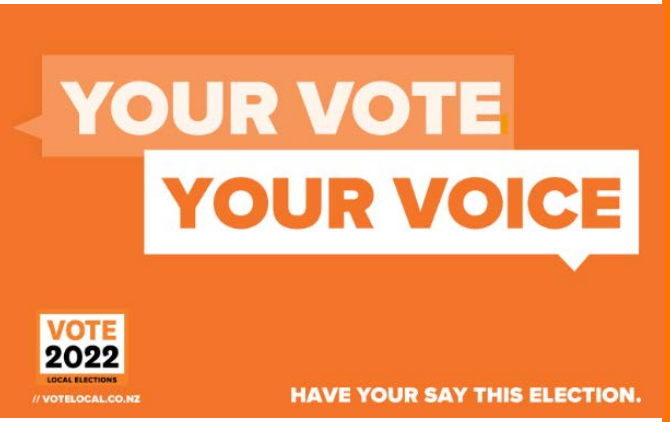

Image: Your Vote, Your Choice

Vote 2022 local elections

- Why is it important to vote in your local elections?
- Have there been any decisions made by your local government that you feel were great decisions? If so, why?

Source: Vote 2022 local elections

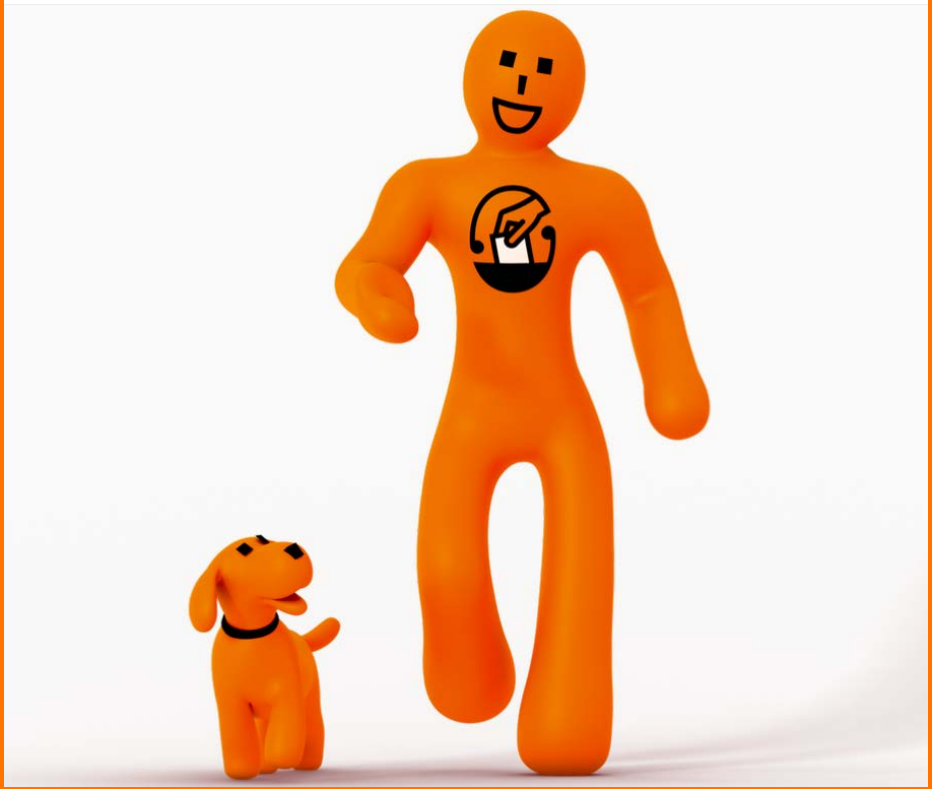

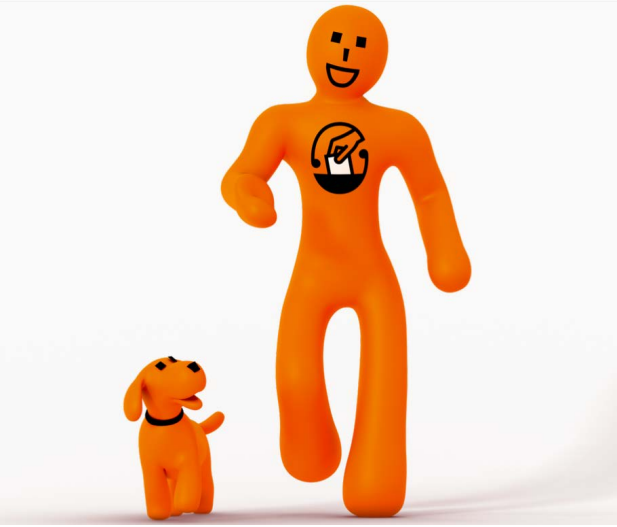

Image: This image is from the Electoral Commission advertising enrolling and voting in parliamentary elections.

Electoral Commission

- Why is it important that you enrol to vote?
- What other ways are there to have your voice heard on issues important to you?
- Find an example of one of the ways people have their voices heard. What was the issue? How were they making their voice heard? Were they successful?

Source: Electoral Commission

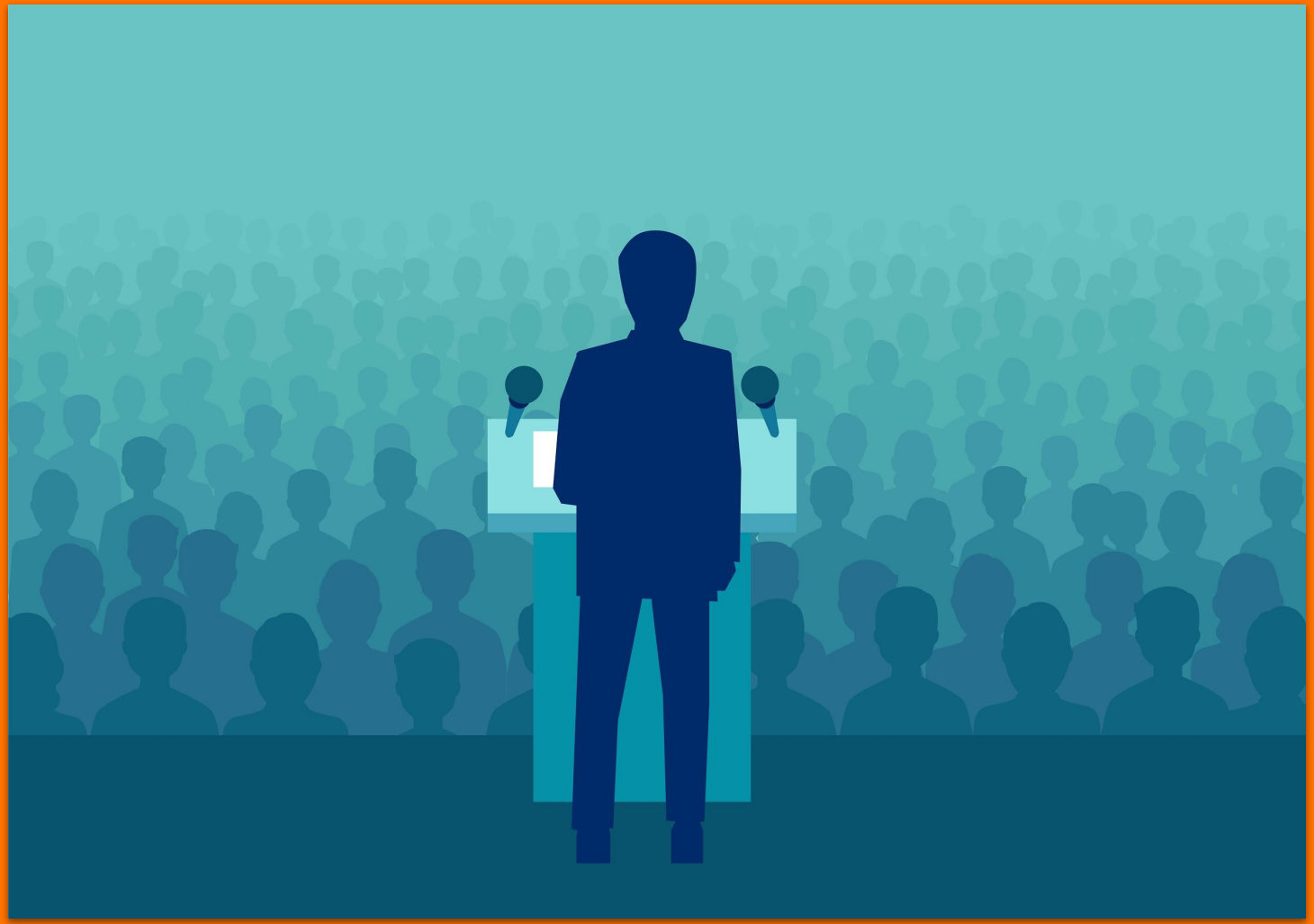

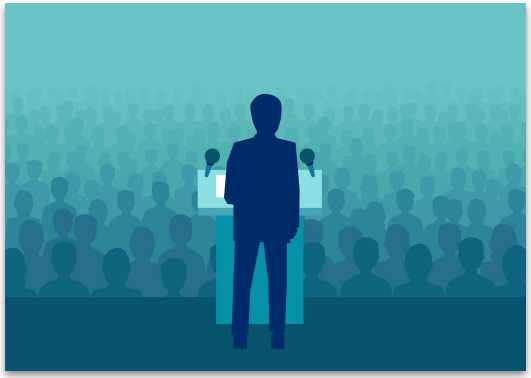

Image: This is an image a person standing at a lectern in front of lots of people.

- What do you think this is an image of? Who do you think the people in the image are?
- What qualities do you think leaders should have?
- How are leaders chosen in your school? In a sports club? In our country? In other countries?
- Do you think there is a fair and unfair way to choose leaders?

Source: iStock

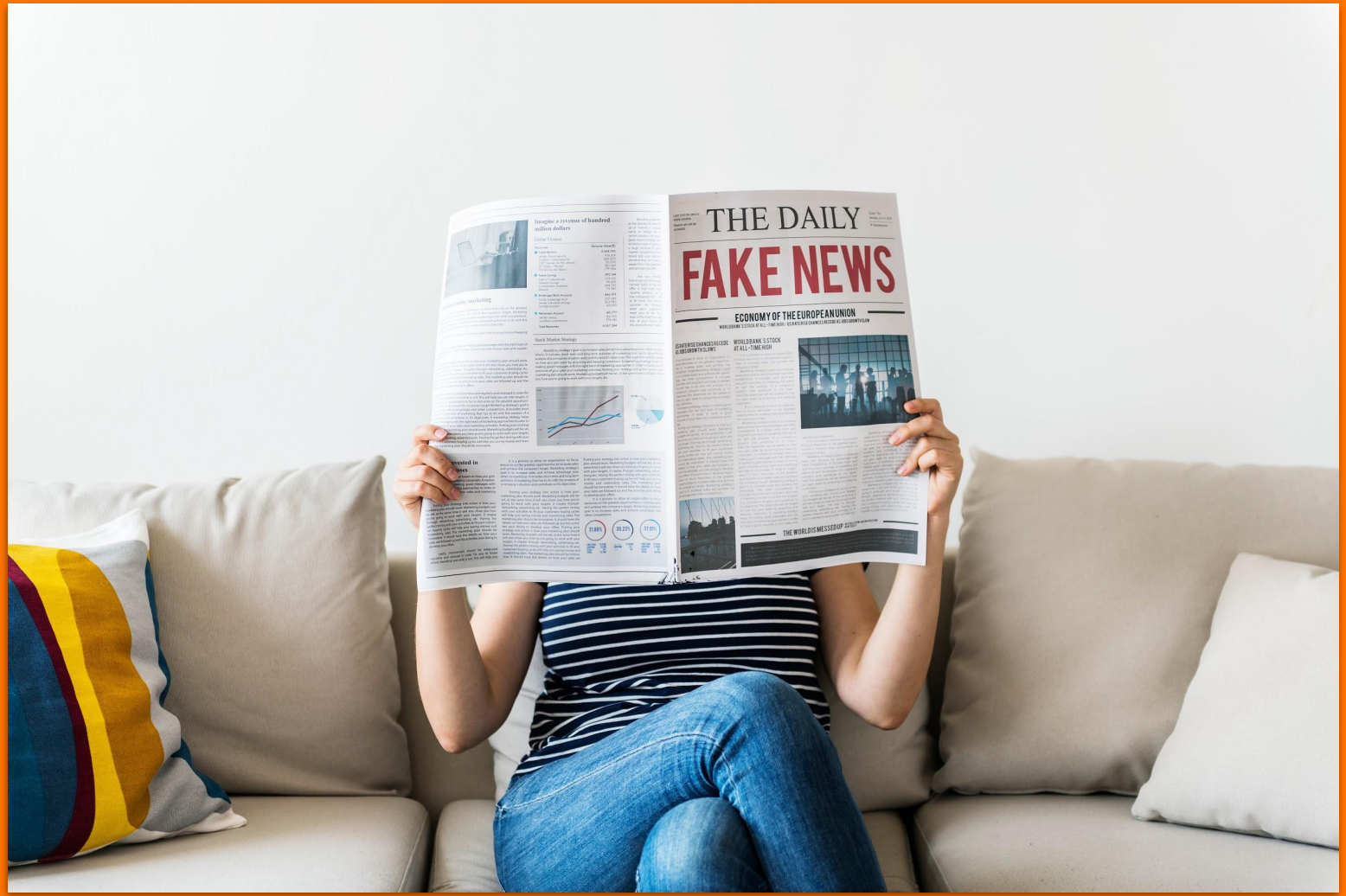
THE DAILY
FAKE NEWS
ECONOMY OF THE EUROPEAN UNION
WORLDBANK'S STOCK AT ALL-TIME HIGH
THE WORLD IS MESSED UP

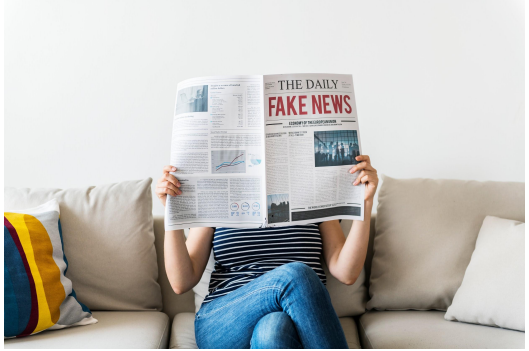

Image: This is a photo of a person reading a newspaper called The Daily, with the headline Fake News.

- Where do you and your family members get information about what is happening in the world around you?
- What is fake news?
- How could fake news affect the outcome of a general or local election?
- Has this happened anywhere?

Source: iStock

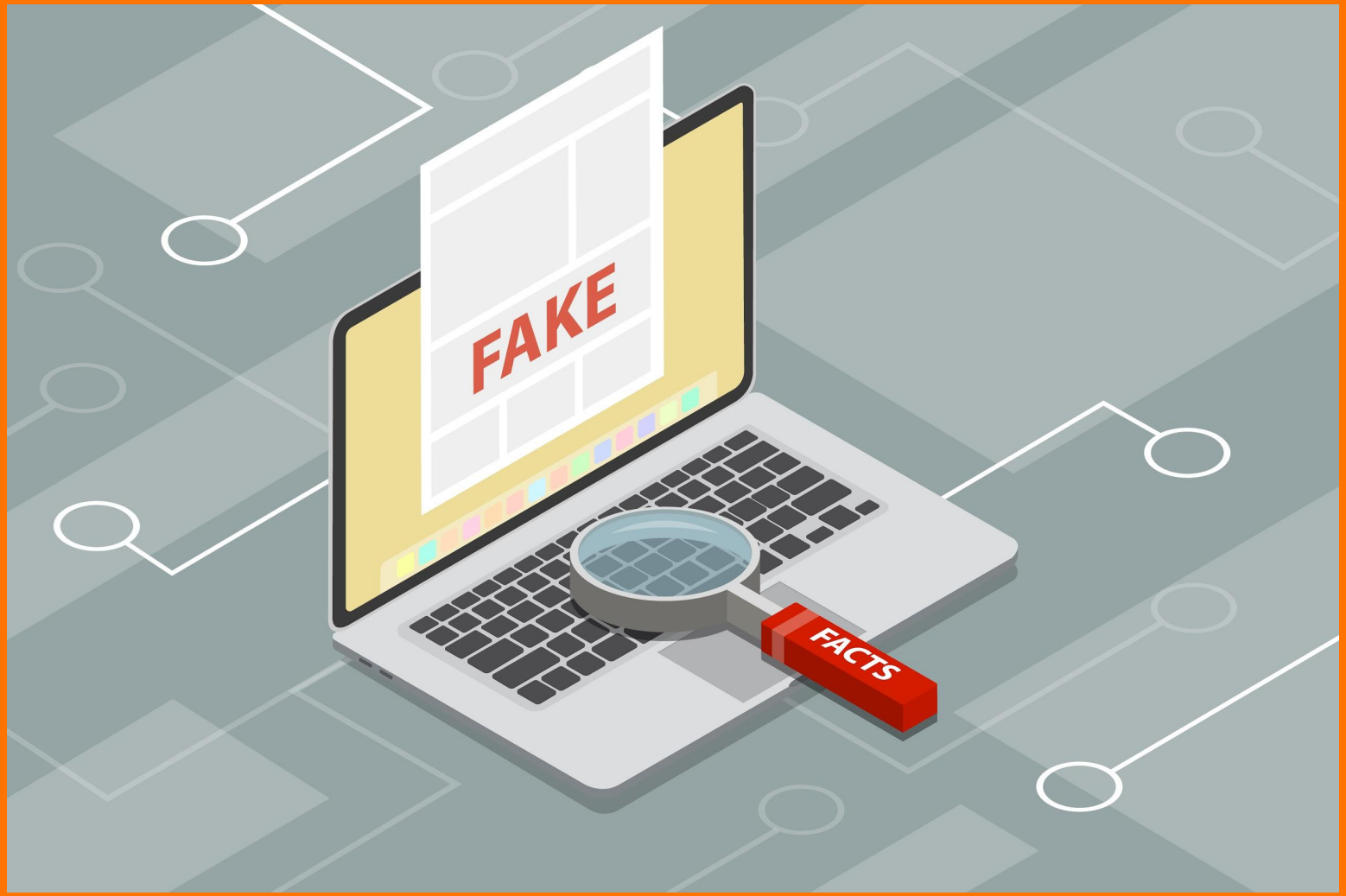
FAKE
FACTS

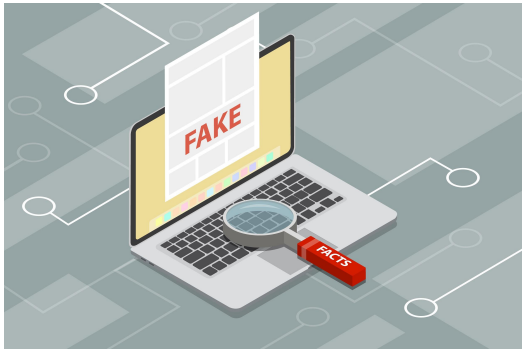

Image: This is an image of a laptop with a news article inside it. On the laptop is a magnifying glass with a label on the handle that says “facts”.

- Where might you find fake news about politics and elections?
- What are some clues you can look out for that something might be fake news?
- Where should you go for reliable information?

Source: iStock

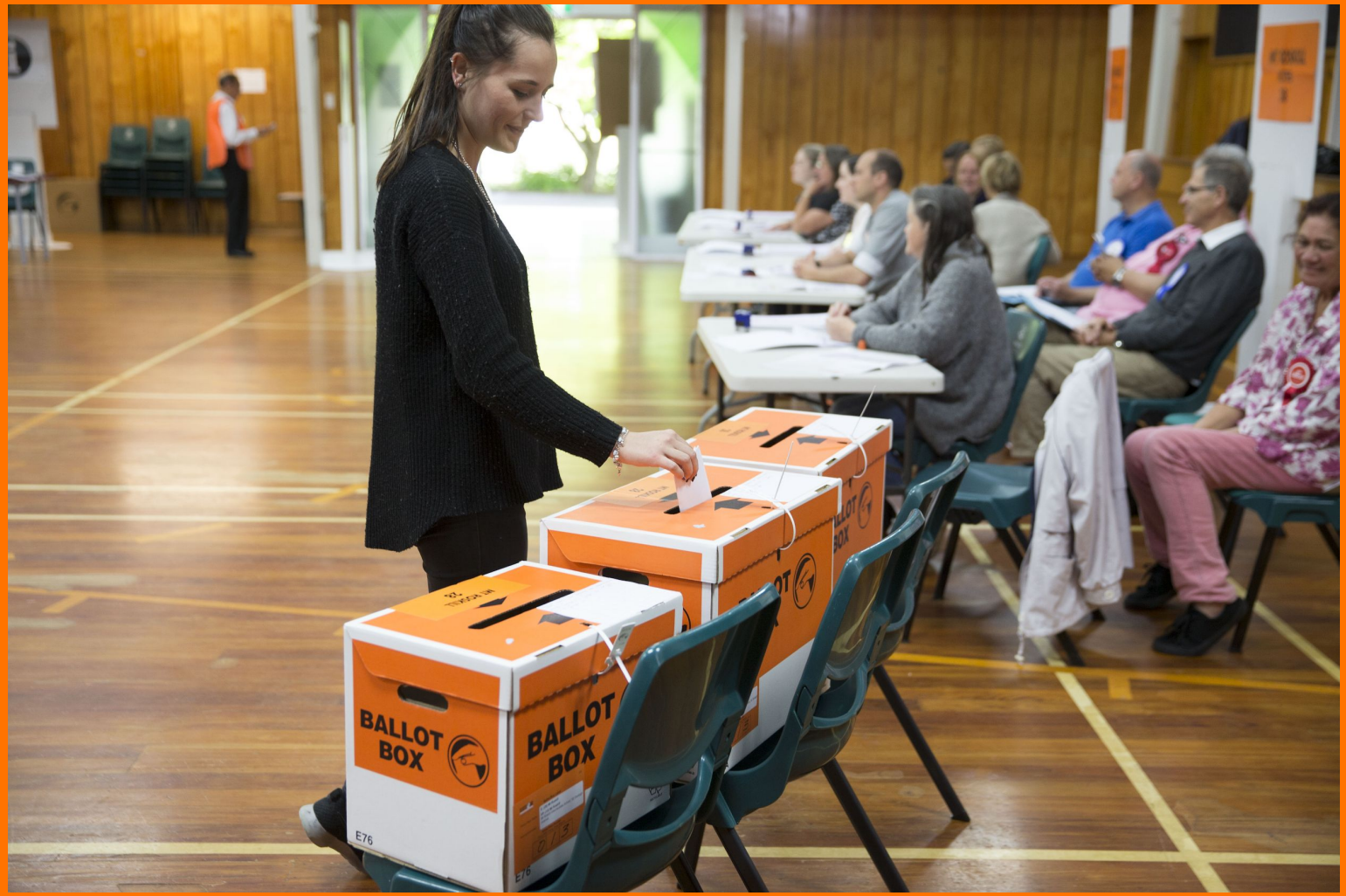
BALLOT BOX
BALLOT BOX
E76

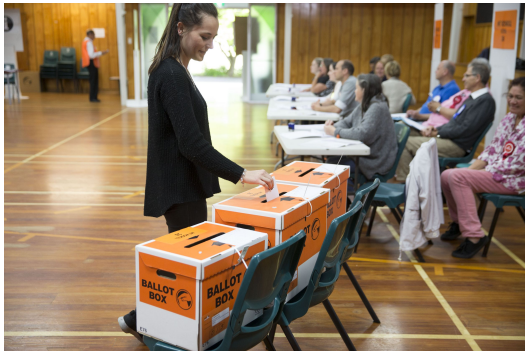

Image: This is a photo of a person placing their vote into a ballot box.

- Have you ever had to vote for a person to be the leader of something?
- Did they win? Did they do a good job? What might have happened if someone else had won the vote?
- Why is it important that everyone eligible to vote in general elections participates?
- What could happen if they do not vote? How long will they have to wait before they get another chance to vote for their chosen leader?

Source: Electoral Commission

Kanohi matara
Visionary

Kaimahi
Worker

He kaikōtuitui
Networker

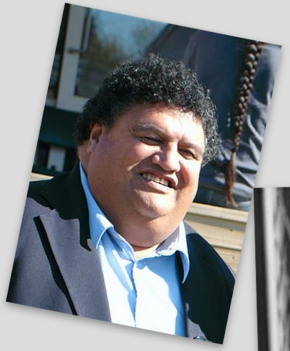

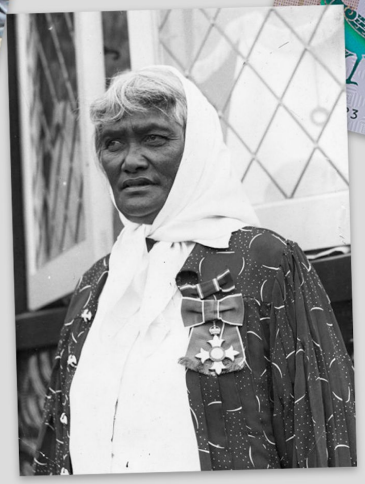

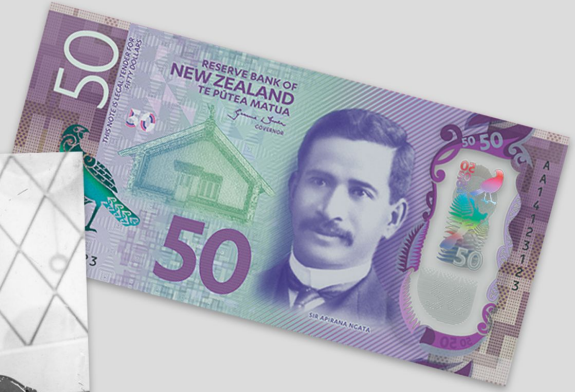

Kaiwhakarite
Manager

Kaitiaki
Guardian

Kaiarataki
Advocate

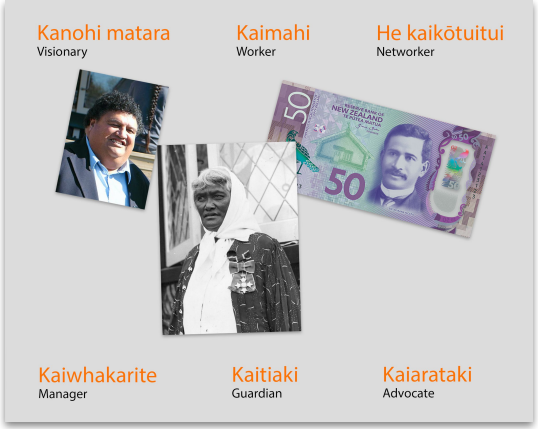

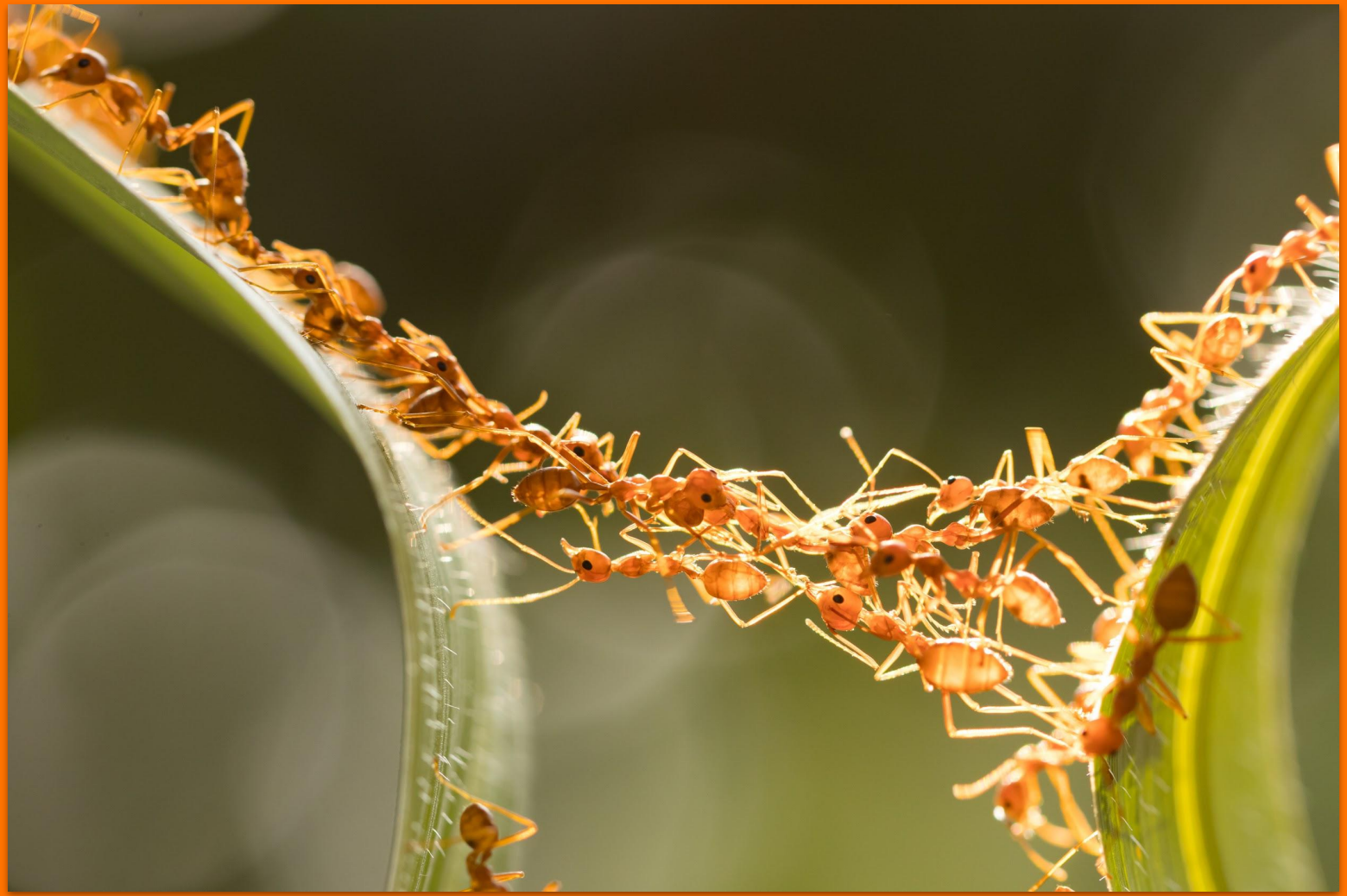

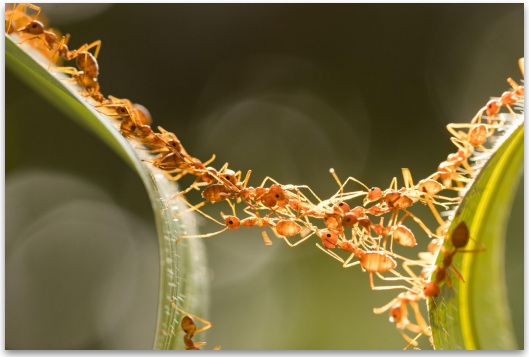

Image: This image has portraits of various rangatira. They are surrounded by the different roles of a good rangatira.

- What is a rangatira?
- How is a rangatira elected to Parliament?
- Why is it important for Māori to have rangatira in Parliament?

Source: Chris Hipkins, Flickr; Alexander Turnbull Library (**Reference:** PAColl-5584-58); Reserve Bank, Flickr

Image: This is a photo of a colony of ants working together on two leaves.

- What do you think the ants are doing? And why do you think they are doing it?
- How would a single ant get to the other leaf if it was on its own?
- What is more effective? Working together or alone?
- How does this relate to people in society?

Source: iStock